MATEMATİK – ÇEVRE ÖLÇÜLERİ

Aşağıdaki şekillerin çevre uzunluklarını hesaplayınız.

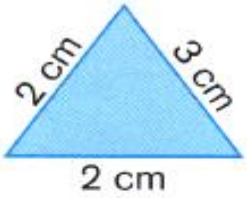

→ *Çevre uzunluğu = ...*

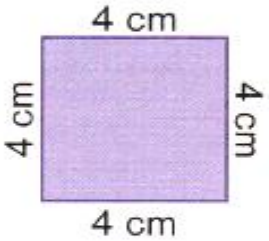

→ *Çevre uzunluğu = ...*

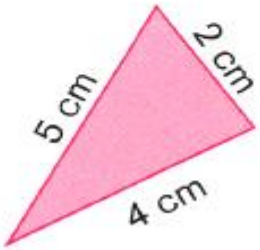

→ *Çevre uzunluğu = ...*

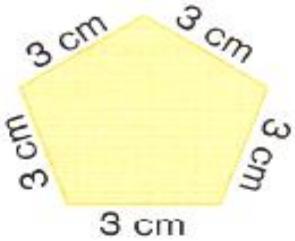

→ *Çevre uzunluğu = ...*

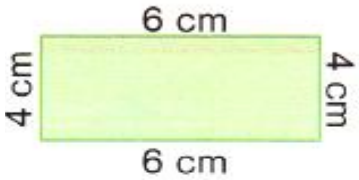

→ *Çevre uzunluğu = ...*

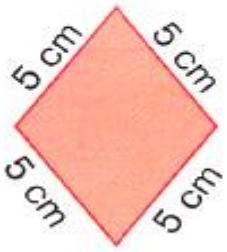

→ *Çevre uzunluğu = ...*

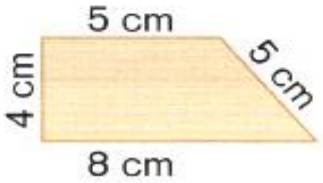

→ *Çevre uzunluğu = ...*

Aşağıdaki şekilleri çevre uzunluklarıyla (aynı sayıları yazarak) eşleştiriniz.

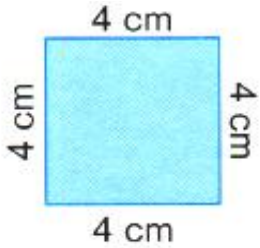

1

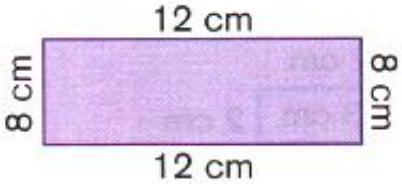

2

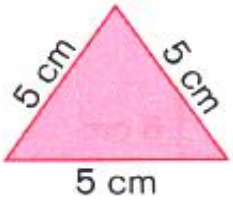

3

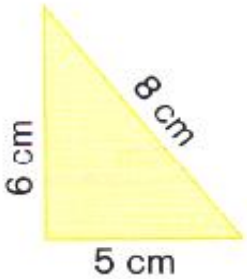

4

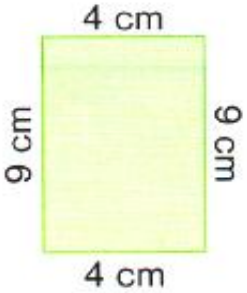

5

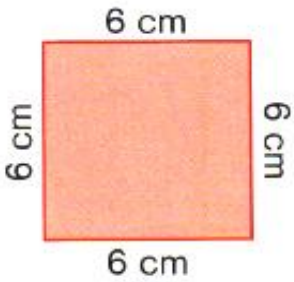

6

○ *Çevre : 40 cm*

○ *Çevre : 15 cm*

○ *Çevre : 26 cm*

○ *Çevre : 16 cm*

○ *Çevre : 24 cm*

○ *Çevre : 19 cm*

Aşağıdaki şekillerin çevre uzunluklarını hesaplayınız.

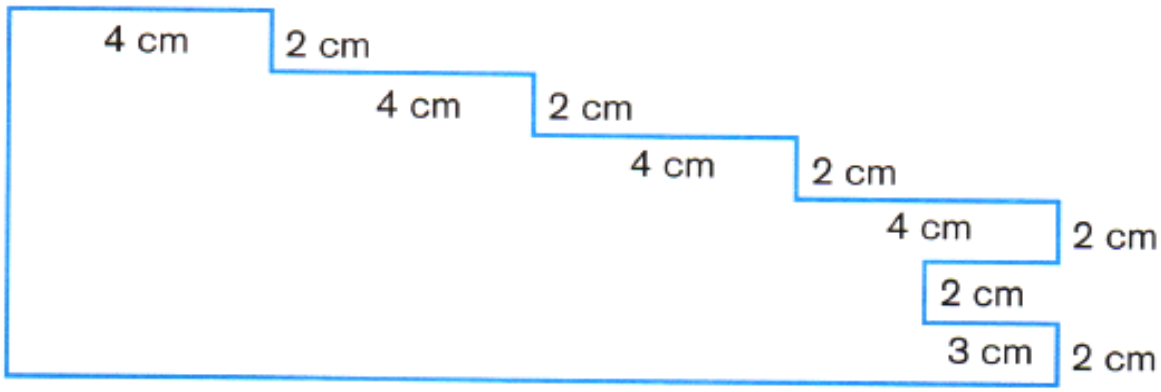

Çevre: .....

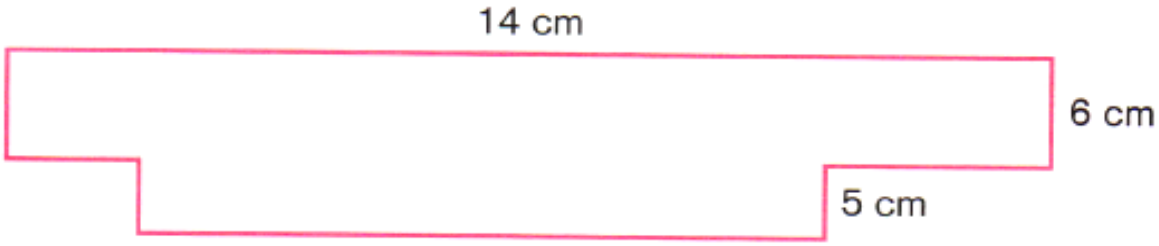

Çevre: .....

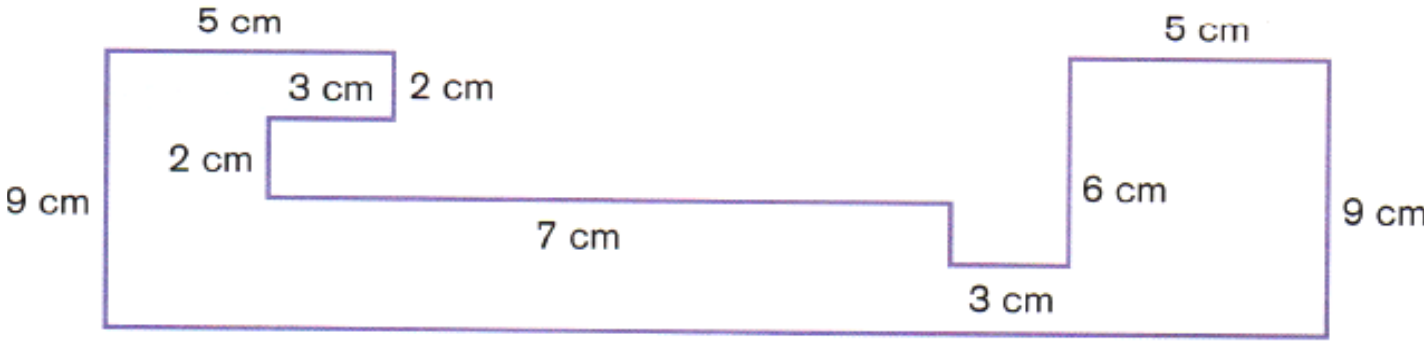

Çevre: .....

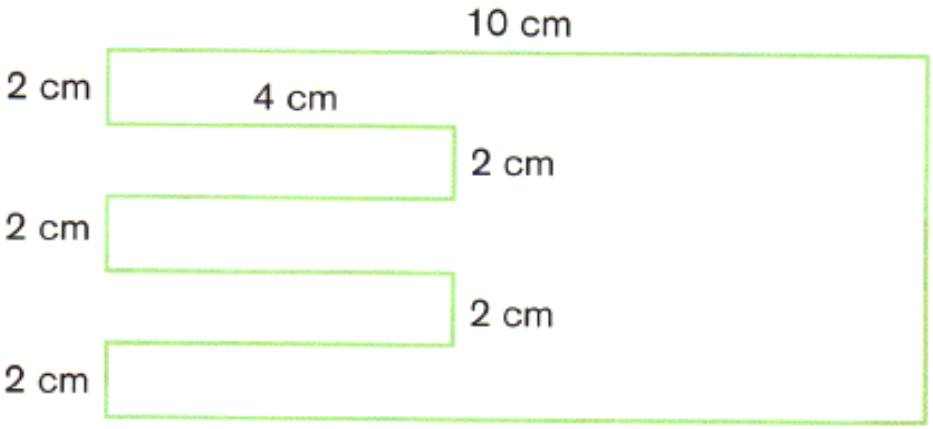

Çevre: .....